Name _____ Date _____

Unit 5 Area of Triangle

- Concepts of base and height of a triangle
- Area of triangle
- Finding the area of composite figures made up of rectangles, squares and triangles

A. Knowledge

1. Identify the height of each triangle given its base.

(a)

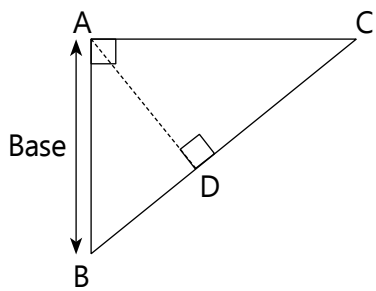

Height = _____

(b)

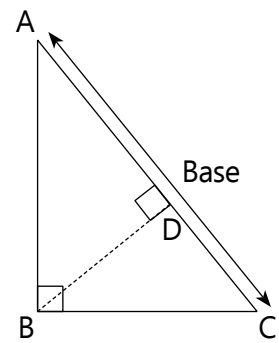

Height = _____

(c)

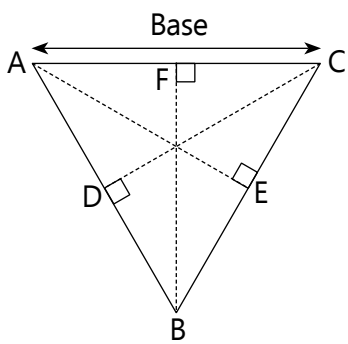

Height = _____

(d)

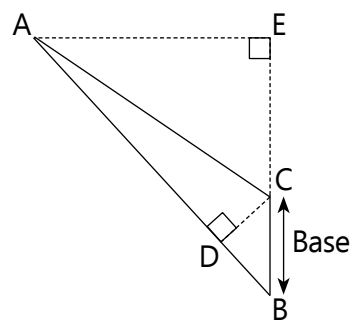

Height = _____